Sharps & Flats Worksheet

Name: _____

1.

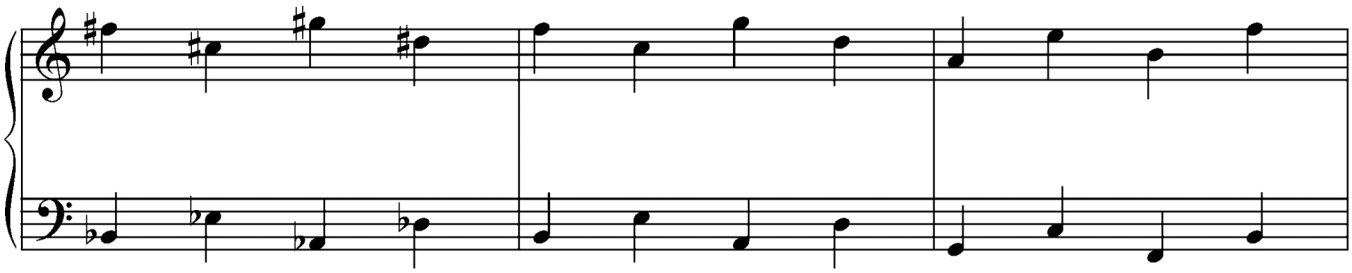

Draw sharps (#) and flats (b) by each quarter note below. The first measure is already completed for you.

2.

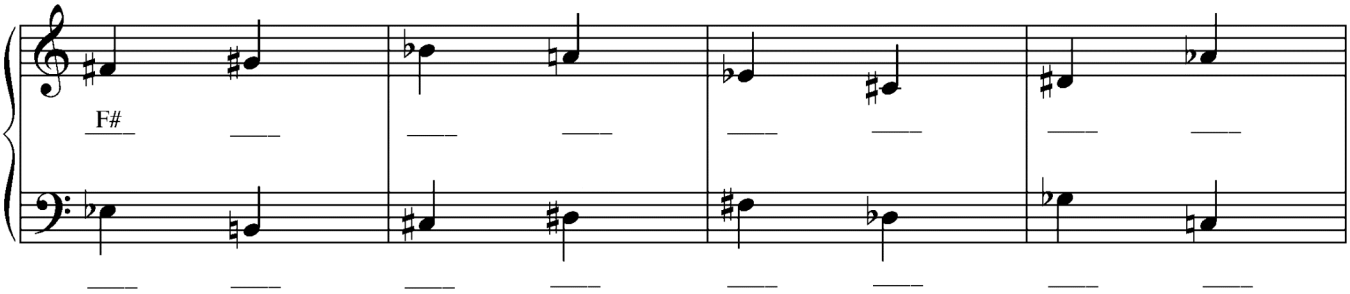

Name the sharp/flat/natural quarter notes below. The first one is done as an example.

3. Label the sharps and flats onto each keyboard below.

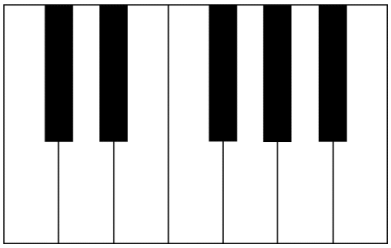

Find C#.

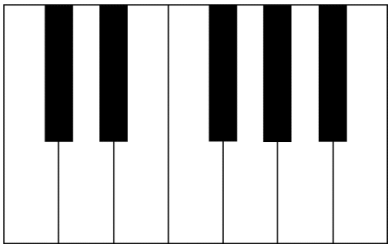

Find Bb.

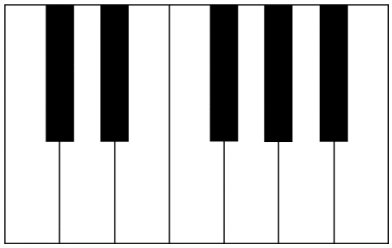

Find F#.

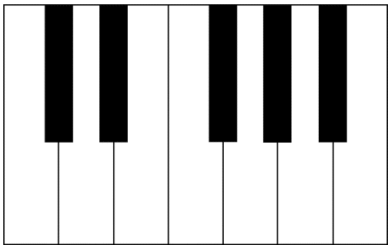

Find Eb.

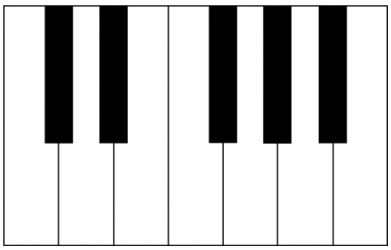

Find D#.

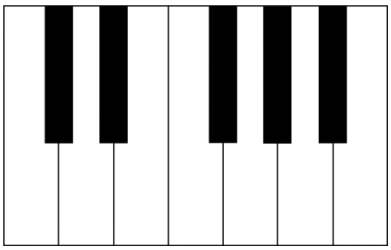

Find Gb.

© 2008 Joy Morin | colorinmypiano.com